Lesson 11: Constant Rate

Classwork

Example 1

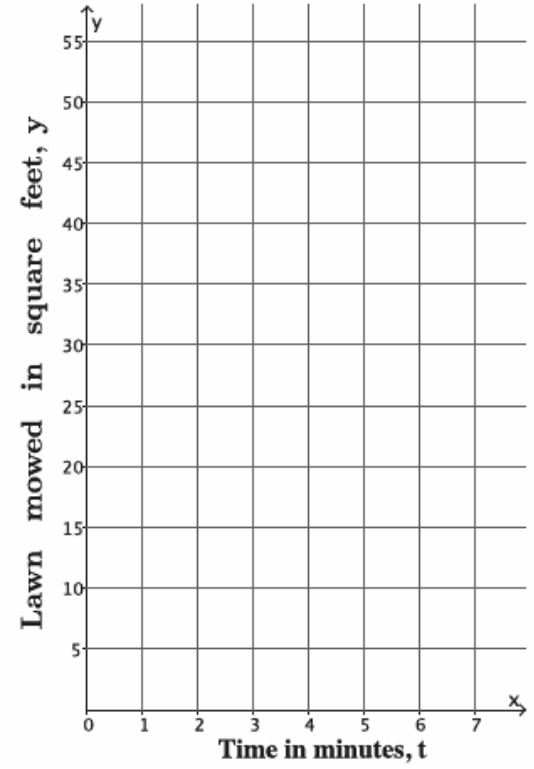

Pauline mows a lawn at a constant rate. Suppose she mows a 35-square-foot lawn in 2.5 minutes. What area, in square feet, can she mow in 10 minutes? t minutes?

t (time in minutes)	Linear Equation:	y (area in square feet)

This work is derived from Eureka Math ™ and licensed by Great Minds. ©2015 Great Minds. eureka-math.org
G8-M4-SE-1.3.0-07.2015

Example 2

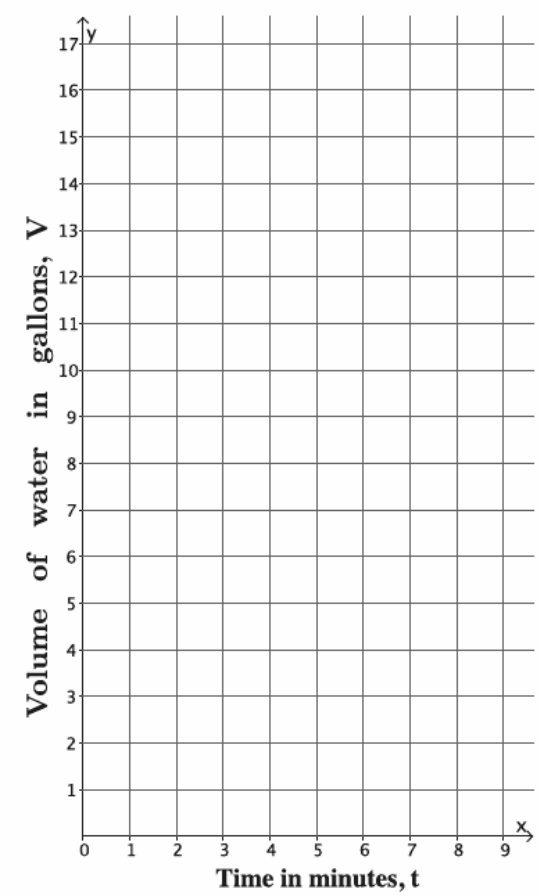

Water flows at a constant rate out of a faucet. Suppose the volume of water that comes out in three minutes is 10.5 gallons. How many gallons of water come out of the faucet in t minutes?

t (time in minutes)	Linear Equation:	V (in gallons)
0		
1		
2		
3		
4		

This work is derived from Eureka Math ™ and licensed by Great Minds. ©2015 Great Minds. eureka-math.org
G8-M4-SE-1.3.0-07.2015

Exercises

1. Juan types at a constant rate. He can type a full page of text in $3\frac{1}{2}$ minutes. We want to know how many pages, p, Juan can type after t minutes.

   a. Write the linear equation in two variables that represents the number of pages Juan types in any given time interval.

   b. Complete the table below. Use a calculator, and round your answers to the tenths place.

t (time in minutes)	Linear Equation:	p (pages typed)
0		
5		
10		
15		
20		

   c.

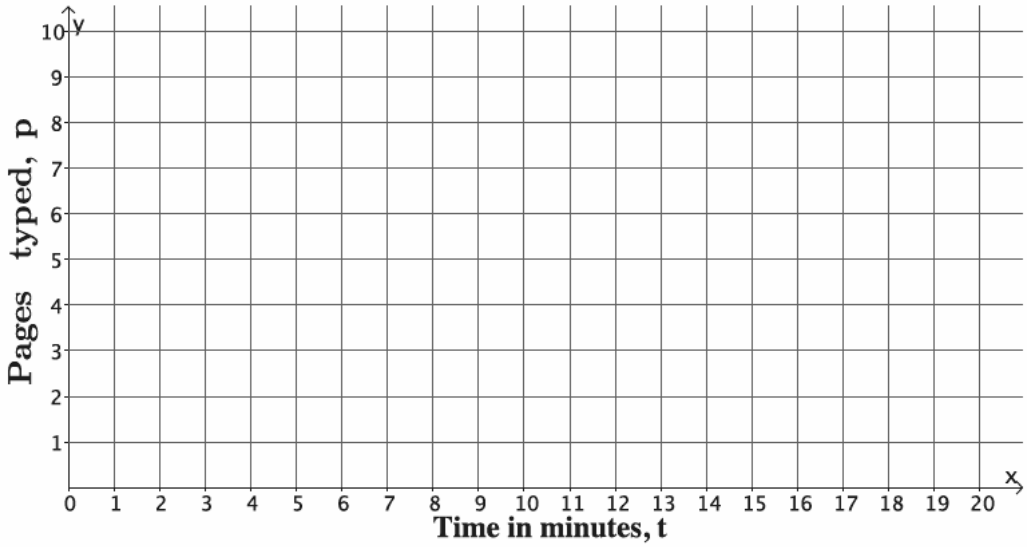

Graph the data on a coordinate plane.

This work is derived from Eureka Math ™ and licensed by Great Minds. ©2015 Great Minds. eureka-math.org
G8-M4-SE-1.3.0-07.2015

d. About how long would it take Juan to type a 5-page paper? Explain.

2. Emily paints at a constant rate. She can paint 32 square feet in 5 minutes. What area, A, in square feet, can she paint in t minutes?

a. Write the linear equation in two variables that represents the number of square feet Emily can paint in any given time interval.

b. Complete the table below. Use a calculator, and round answers to the tenths place.

t (time in minutes)	Linear Equation:	A (area painted in square feet)
0		
1		
2		
3		
4		

This work is derived from Eureka Math ™ and licensed by Great Minds. ©2015 Great Minds. eureka-math.org
G8-M4-SE-1.3.0-07.2015

c.

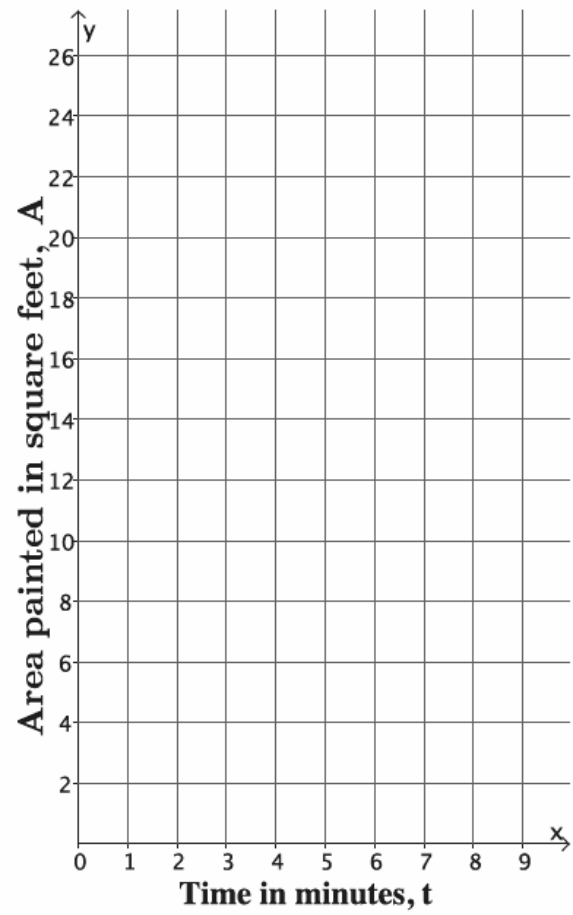

Graph the data on a coordinate plane.

d. About how many square feet can Emily paint in $2\frac{1}{2}$ minutes? Explain.

3. Joseph walks at a constant speed. He walked to a store that is one-half mile away in 6 minutes. How many miles, m, can he walk in t minutes?

a. Write the linear equation in two variables that represents the number of miles Joseph can walk in any given time interval, t.

This work is derived from Eureka Math ™ and licensed by Great Minds. ©2015 Great Minds. eureka-math.org
G8-M4-SE-1.3.0-07.2015

b. Complete the table below. Use a calculator, and round answers to the tenths place.

t (time in minutes)	Linear Equation:	m (distance in miles)
0		
30		
60		
90		
120		

c.

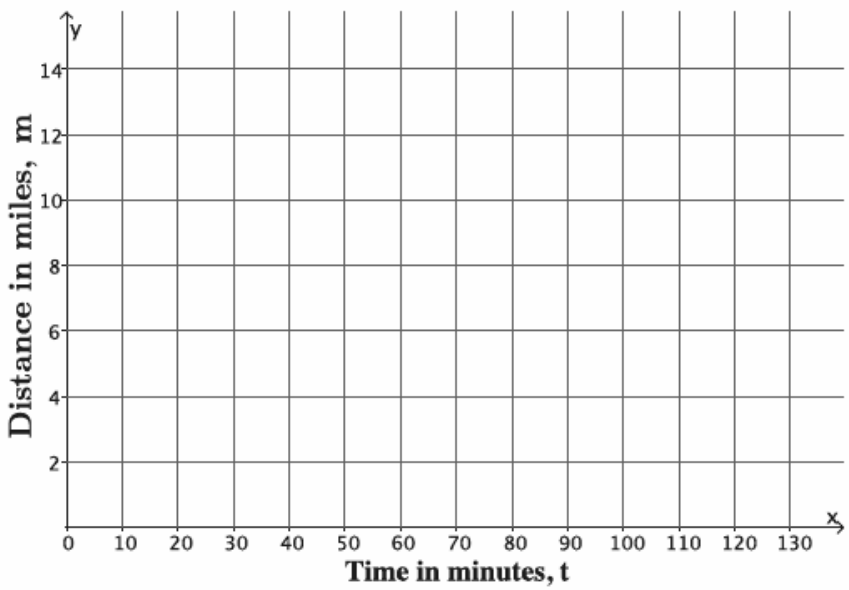

Graph the data on a coordinate plane.

d. Joseph's friend lives 4 miles away from him. About how long would it take Joseph to walk to his friend's house? Explain.

This work is derived from Eureka Math ™ and licensed by Great Minds. ©2015 Great Minds. eureka-math.org
G8-M4-SE-1.3.0-07.2015

Lesson Summary

When constant rate is stated for a given problem, then you can express the situation as a two-variable equation. The equation can be used to complete a table of values that can then be graphed on a coordinate plane.

Problem Set

1. A train travels at a constant rate of 45 miles per hour.
   a. What is the distance, d, in miles, that the train travels in t hours?
   b. How many miles will it travel in 2.5 hours?

2. Water is leaking from a faucet at a constant rate of $\frac{1}{3}$ gallon per minute.
   a. What is the amount of water, w, in gallons per minute, that is leaked from the faucet after t minutes?
   b. How much water is leaked after an hour?

3. A car can be assembled on an assembly line in 6 hours. Assume that the cars are assembled at a constant rate.
   a. How many cars, y, can be assembled in t hours?
   b. How many cars can be assembled in a week?

4. A copy machine makes copies at a constant rate. The machine can make 80 copies in $2\frac{1}{2}$ minutes.
   a. Write an equation to represent the number of copies, n, that can be made over any time interval in minutes, t.
   b. Complete the table below.

t (time in minutes)	Linear Equation:	n (number of copies)
0		
0.25		
0.5		
0.75		
1		

This work is derived from Eureka Math ™ and licensed by Great Minds. ©2015 Great Minds. eureka-math.org
G8-M4-SE-1.3.0-07.2015

c.

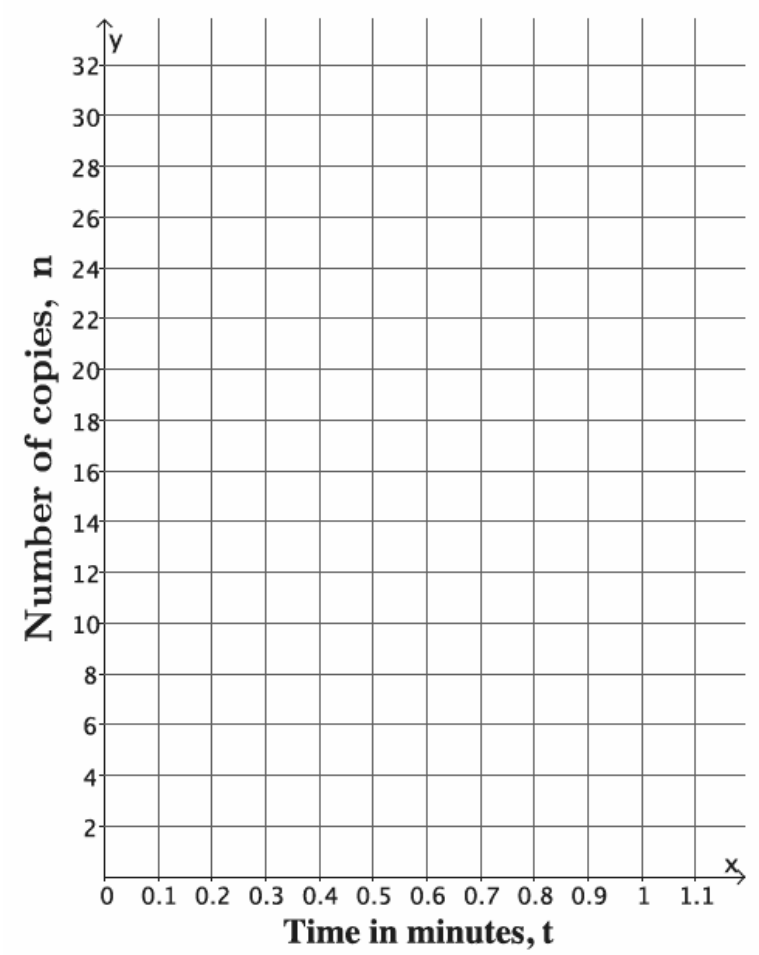

Graph the data on a coordinate plane.

d. The copy machine runs for 20 seconds and then jams. About how many copies were made before the jam occurred? Explain.

This work is derived from Eureka Math ™ and licensed by Great Minds. ©2015 Great Minds. eureka-math.org
G8-M4-SE-1.3.0-07.2015

5. Connor runs at a constant rate. It takes him 34 minutes to run 4 miles.

   a. Write the linear equation in two variables that represents the number of miles Connor can run in any given time interval in minutes, t.

   b. Complete the table below. Use a calculator, and round answers to the tenths place.

t (time in minutes)	Linear Equation:	m (distance in miles)
0		
15		
30		
45		
60		

   c.

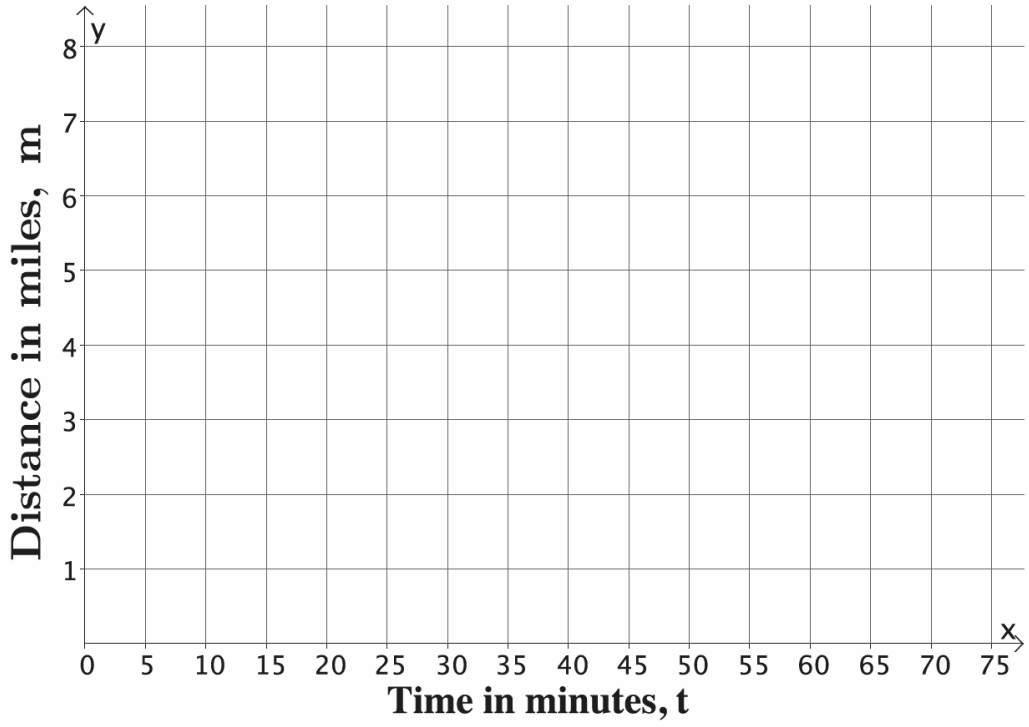

Graph the data on a coordinate plane.

   d. Connor ran for 40 minutes before tripping and spraining his ankle. About how many miles did he run before he had to stop? Explain.

This work is derived from Eureka Math ™ and licensed by Great Minds. ©2015 Great Minds. eureka-math.org
G8-M4-SE-1.3.0-07.2015